Telling the Time

Write down the time each clock is showing on the line underneath.

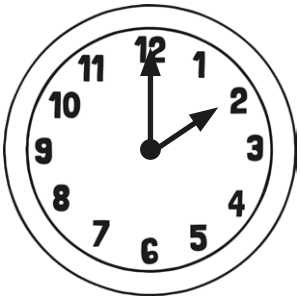

_____

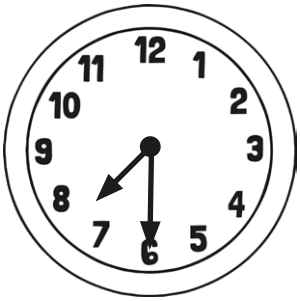

_____

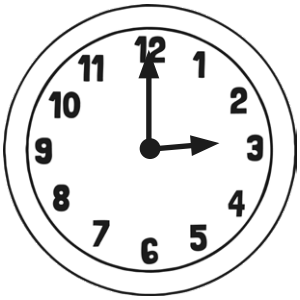

_____

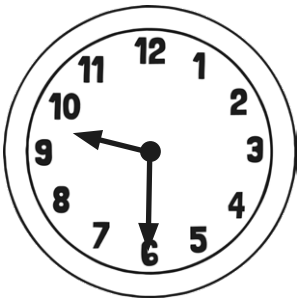

_____

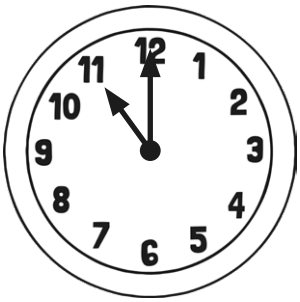

_____

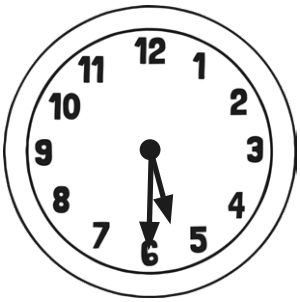

_____

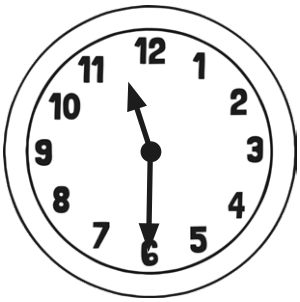

_____

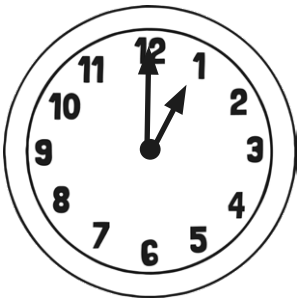

_____

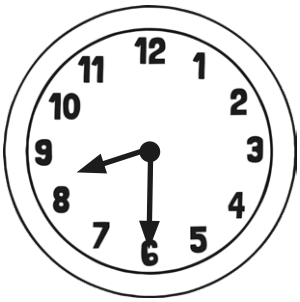

_____

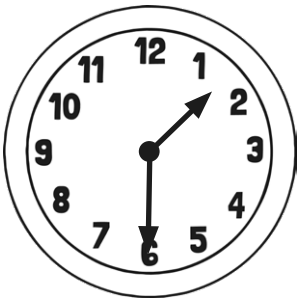

_____

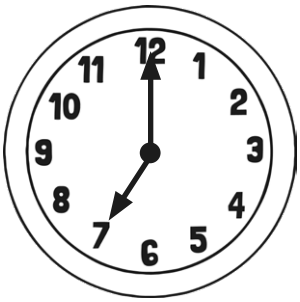

_____

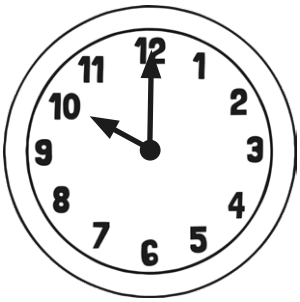

_____

Telling the Time **Answers**

Write down the time each clock is showing on the line underneath.

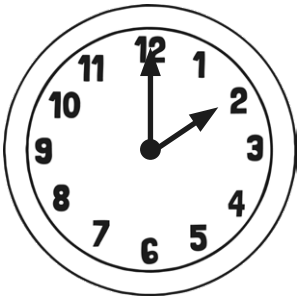 **2 o'clock / 2:00**	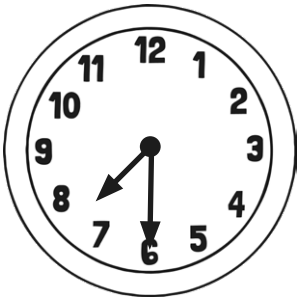 **Half past 7 / 7:30**	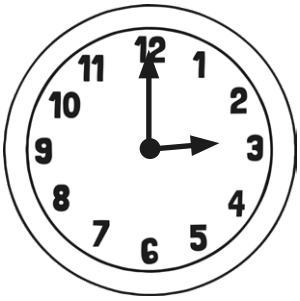 **3 o'clock / 3:00**
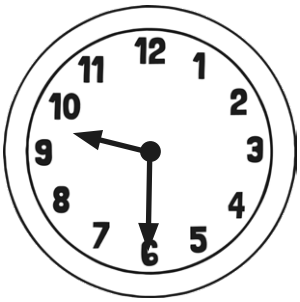 **Half past 9 / 9:30**	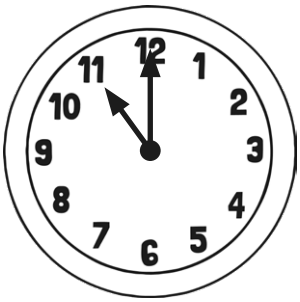 **11 o'clock / 11:00**	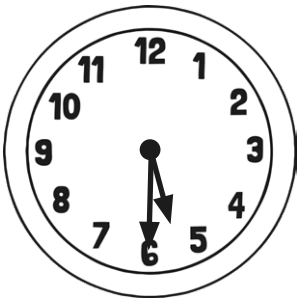 **Half past 5 / 5:30**
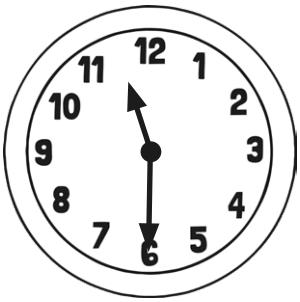 **Half past 11 / 11:30**	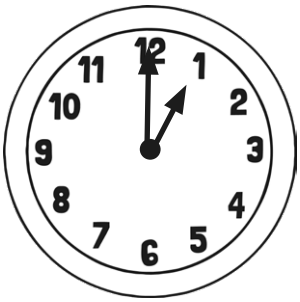 **1 o'clock / 1:00**	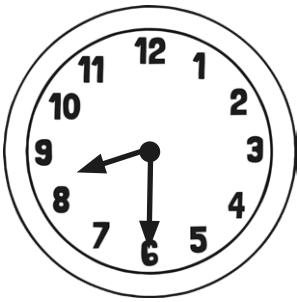 **Half past 8 / 8:30**
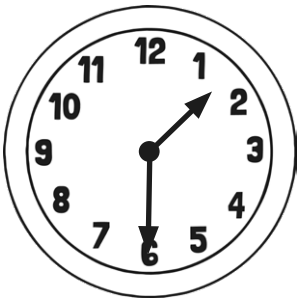 **Half past 1 / 1:30**	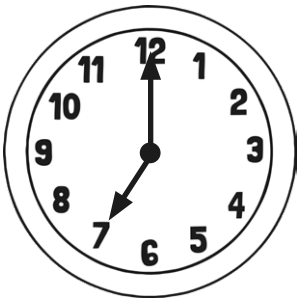 **7 o'clock / 7:00**	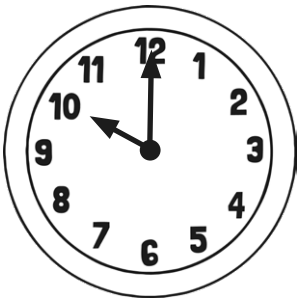 **10 o'clock / 10:00**